# Maths

## Measurement



REGENT STUDIES
Focused education on life's walk!
www.regentstudies.com

# Hours

REGENT STUDIES
Focused education on life's walk!
www.regentstudies.com

# Aim

- I can measure and record time in hours.

# Success Criteria

- I can count how many hours have passed between two times.
- I can record my answers.

REGENT STUDIES
Focused education on life's walk!
www.regentstudies.com

# Stopwatch

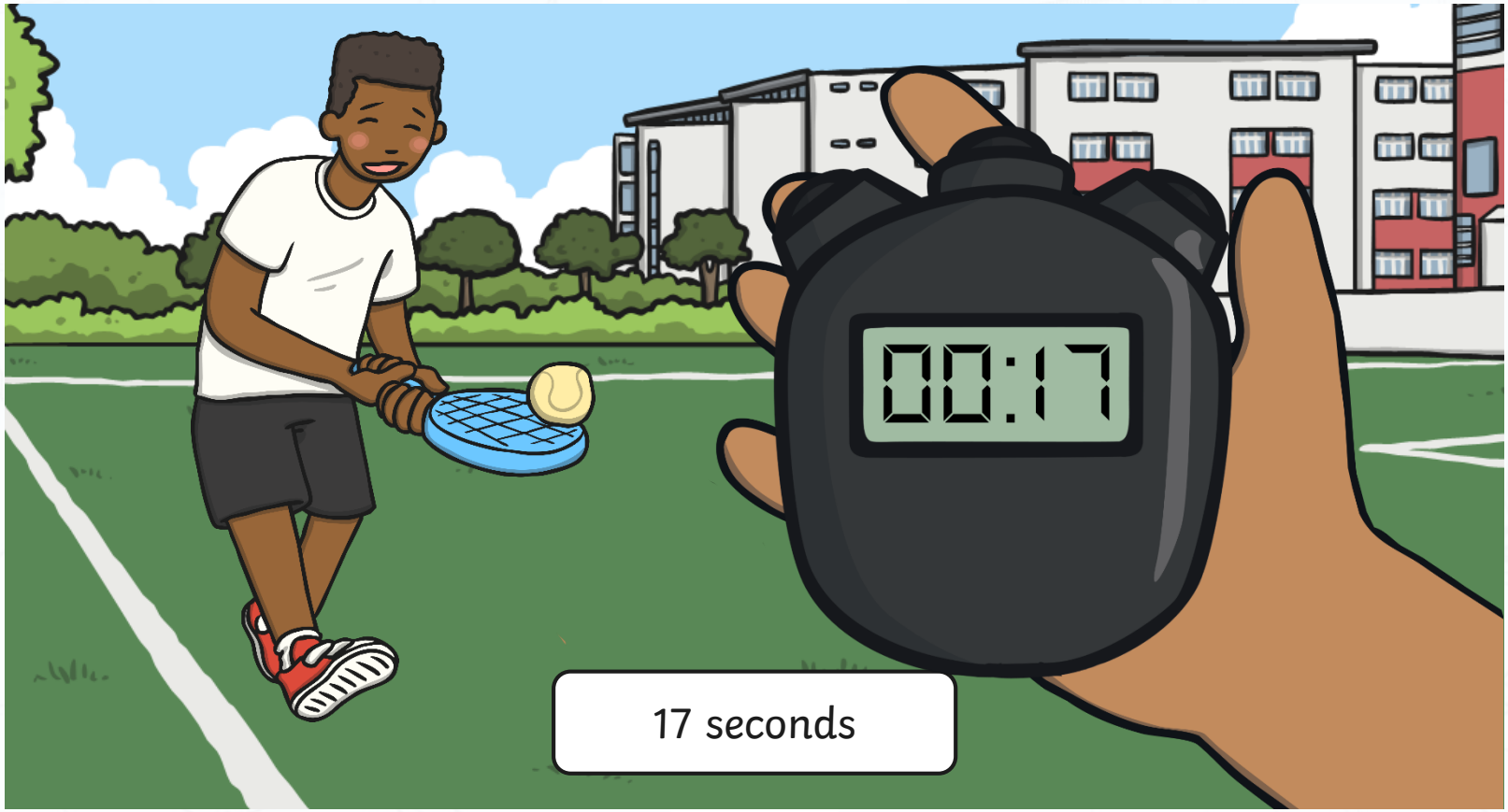

How many seconds has the stopwatch measured?

17 seconds

REGENT STUDIES
Focused education on life's walk!
www.regentstudies.com

# Stopwatch

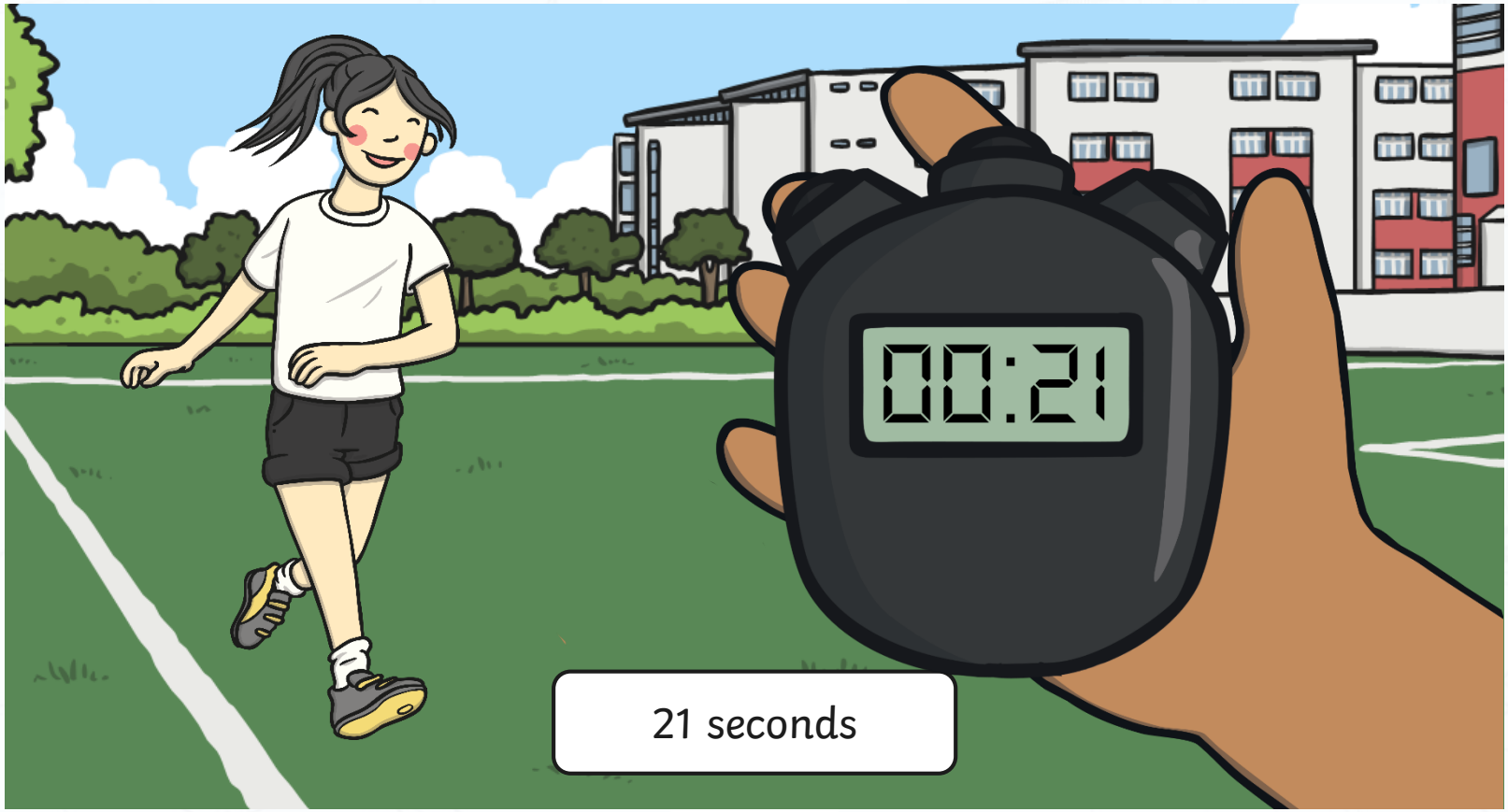

How many seconds has the stopwatch measured?

21 seconds

REGENT STUDIES
Focused education on life's walk!
www.regentstudies.com

# Stopwatch

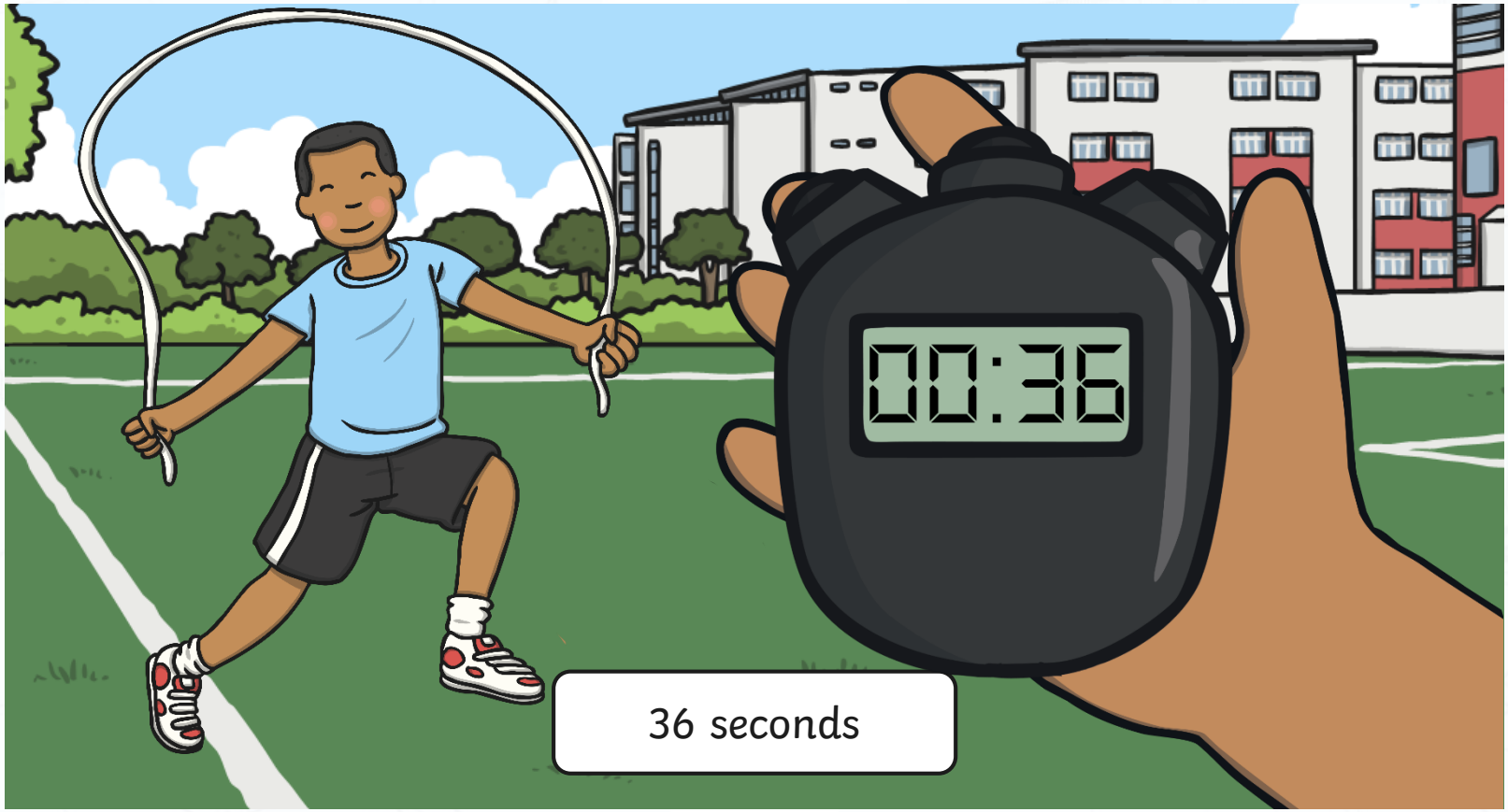

How many seconds has the stopwatch measured?

36 seconds

REGENT STUDIES
Focused education on life's walk!
www.regentstudies.com

# Stopwatch

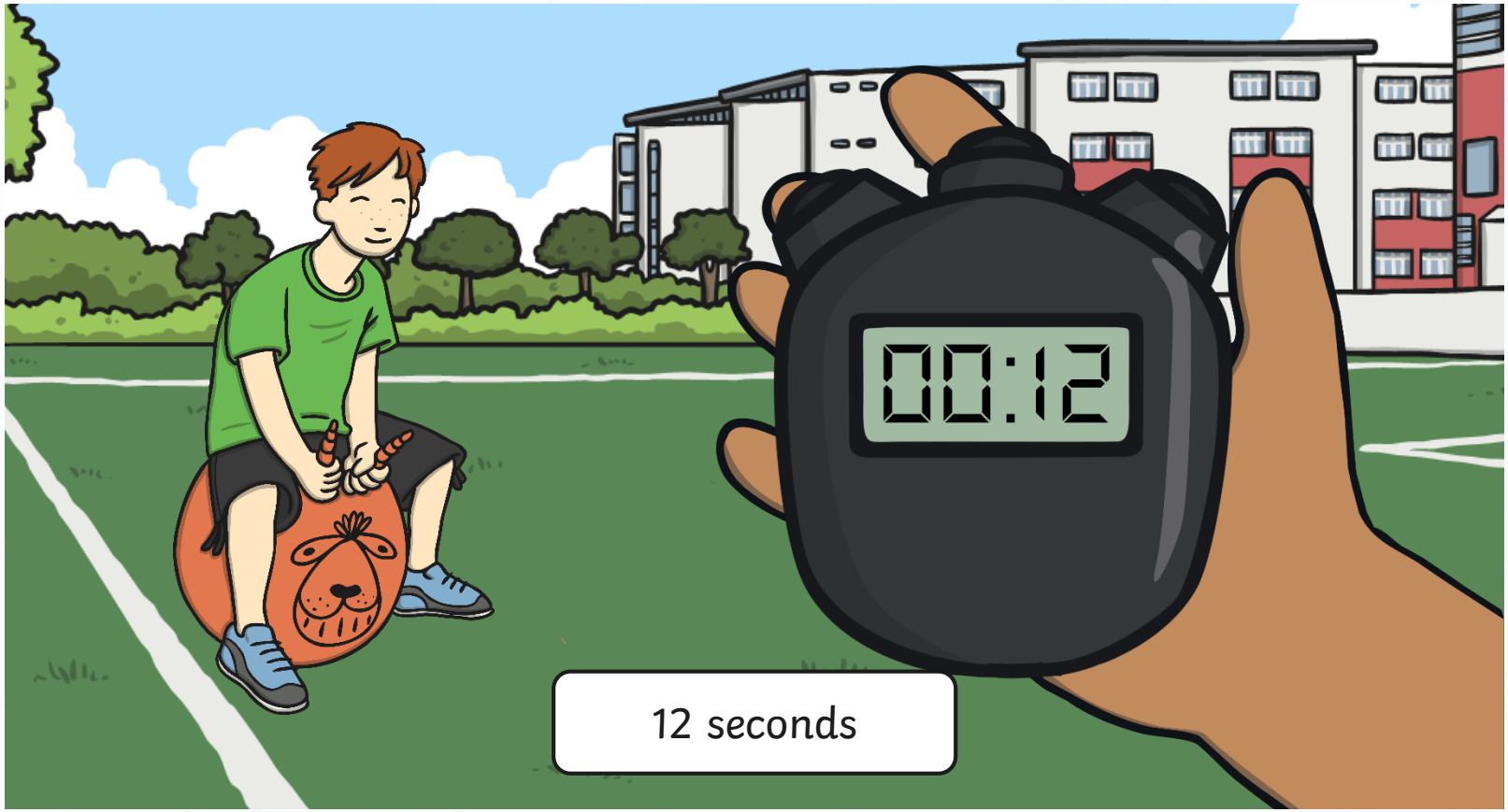

How many seconds has the stopwatch measured?

12 seconds

REGENT STUDIES
Focused education on life's walk!
www.regentstudies.com

# Stopwatch

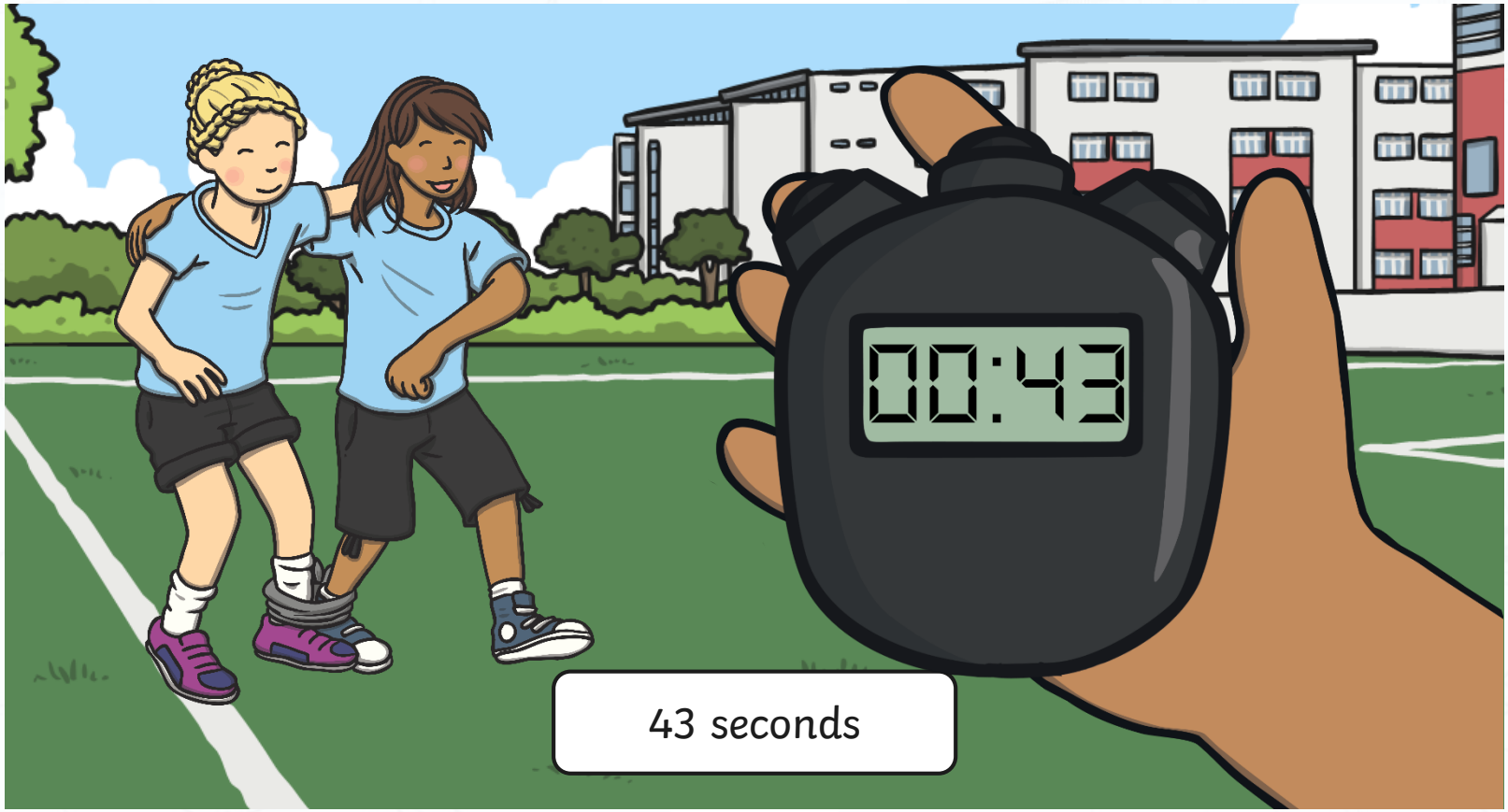

How many seconds has the stopwatch measured?

43 seconds

REGENT STUDIES
Focused education on life's walk!
www.regentstudies.com

# Time

Whole Class

Time is measured in years, months, weeks, days, hours, minutes and seconds.

1 day is made up of **24 hours**.

1 hour is made up of **60 minutes**.

1 minute is made of **60 seconds**.

REGENT STUDIES
Focused education on life's walk!
www.regentstudies.com

# Time

Whole Class

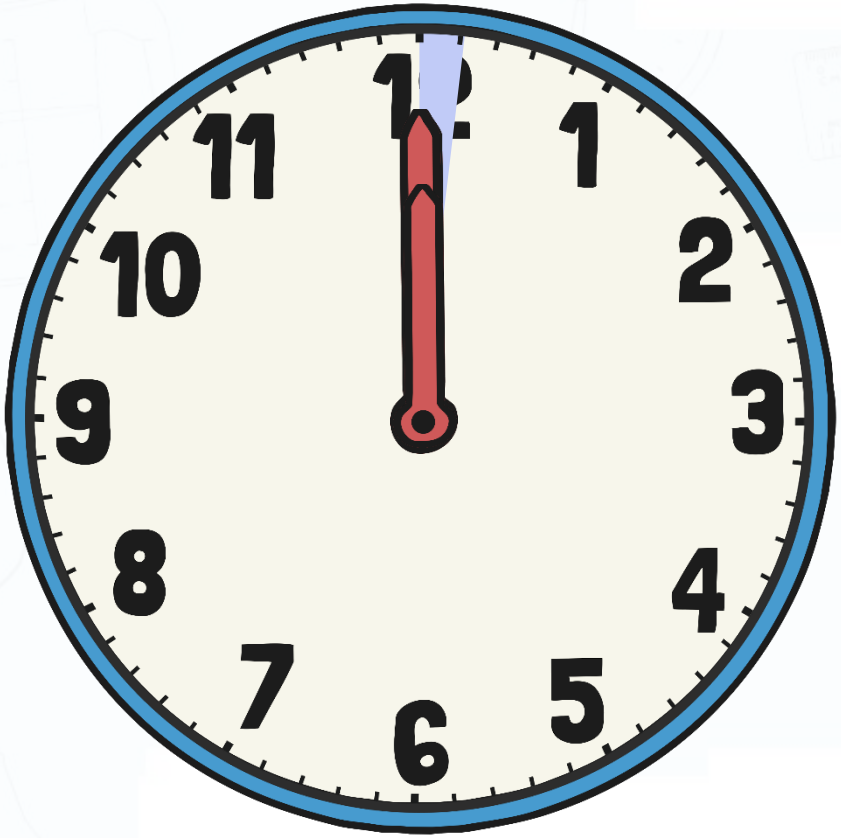

We use clocks to tell us about the hours, minutes and seconds in a day.

Some clocks have a long thin hand that moves very fast. This hand takes 60 seconds for the hand to travel all the way around the clock. We call this the second hand.

It takes 60 seconds for the hand to travel all the way around the clock. This is called the minute hand.

The small hand takes 12 hours to travel all the way around the clock. This hand tells us what hour it is closest to. We call this the hour hand.

Each time the hand moves past a number, it has been one second.

Each time the hand moves past a number, it has been one minute.

REGENT STUDIES
Focused education on life's walk!
www.regentstudies.com

# Time

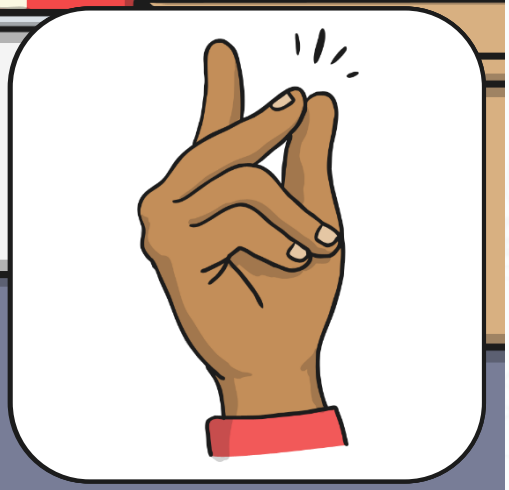

Whole Class

An hour is quite long. There are 24 hours in a day. It takes about an hour to have a maths lesson.

A minute is quite short. There are 60 minutes in one hour. It takes about a minute to put your shoes on.

A second is very short. There are 60 seconds in a minute. It takes about a second to click your fingers, or take a breath.

Today we are going to learn about hours.

REGENT STUDIES
Focused education on life's walk!
www.regentstudies.com

# How Many Hours?

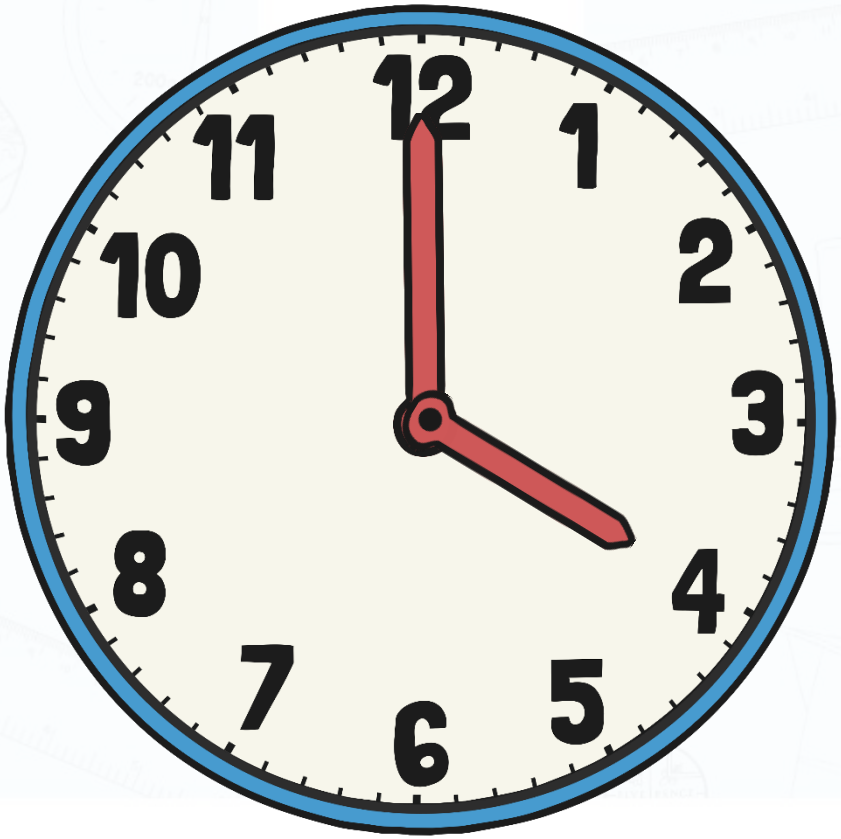

To count how many hours are between two times, start at the first time and count on until you reach the next time.

REGENT STUDIES
Focused education on life's walk!
www.regentstudies.com

# How Many Hours?

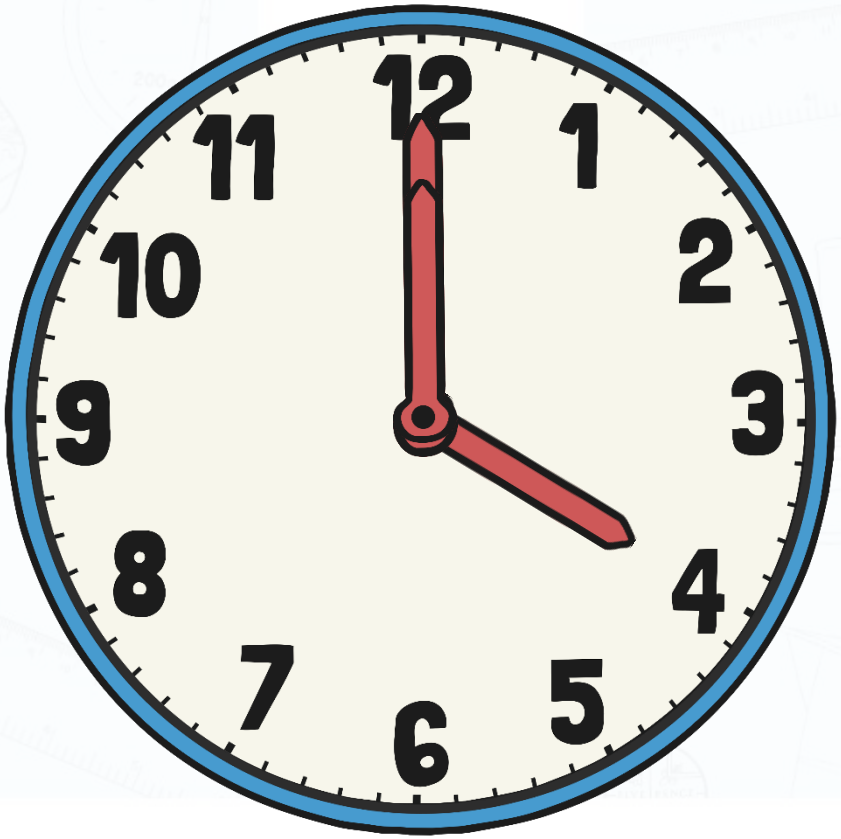

How many hours has it been since 12 o'clock?

It has been 4 hours since 12 o'clock.

REGENT STUDIES
Focused education on life's walk!
www.regentstudies.com

# How Many Hours?

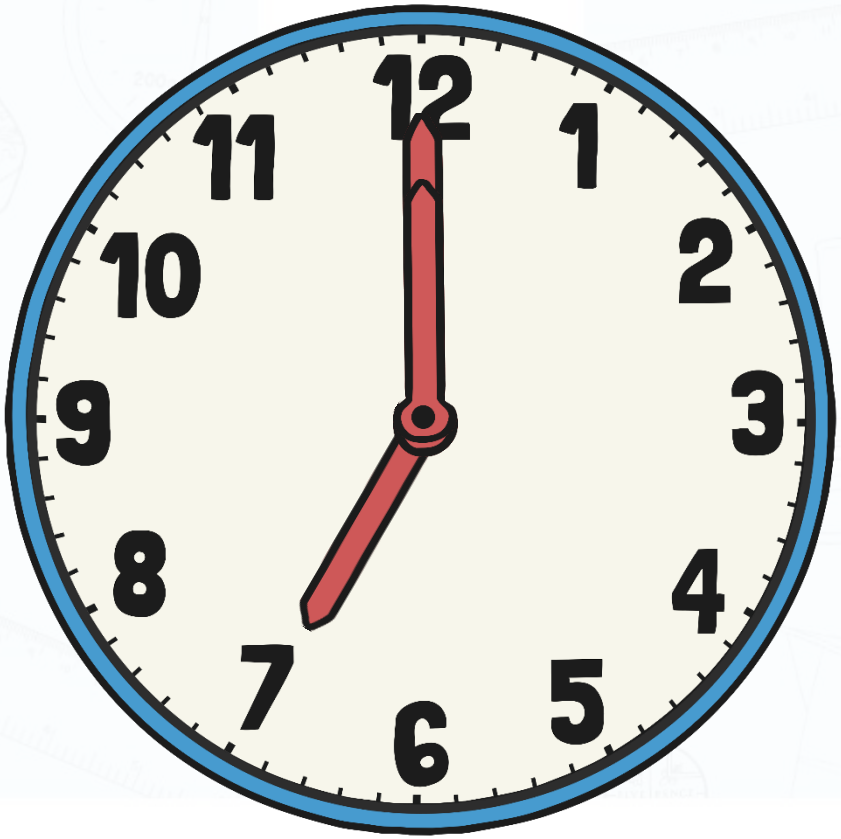

How many hours has it been since 12 o'clock?

It has been 7 hours since 12 o'clock.

REGENT STUDIES
Focused education on life's walk!
www.regentstudies.com

# How Many Hours?

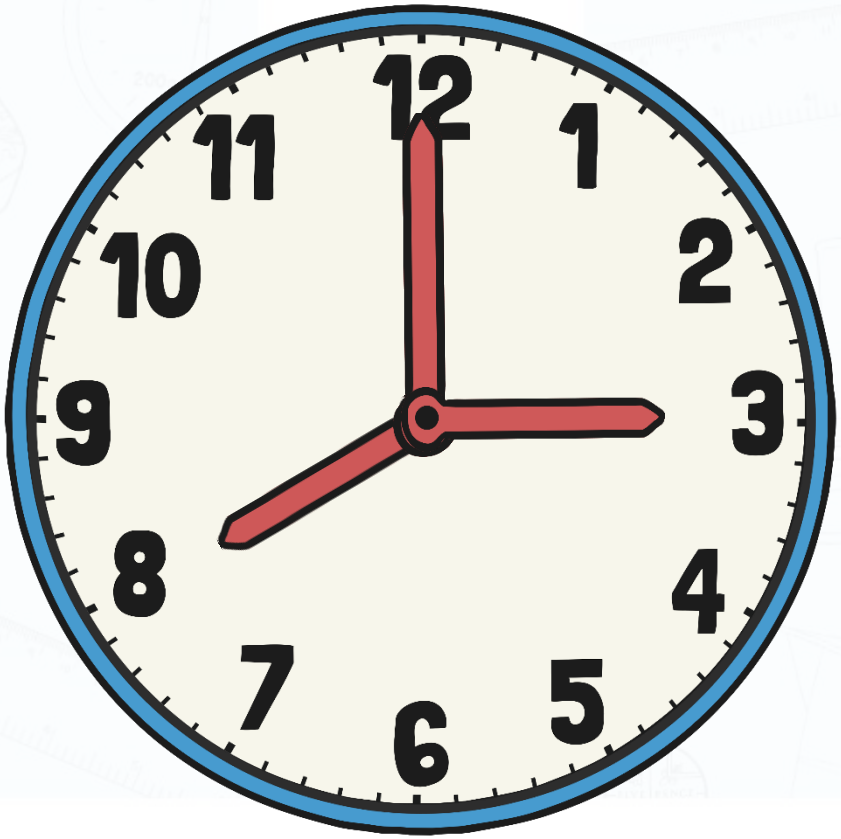

How many hours has it been since 3 o'clock?

It has been 5 hours since 3 o'clock.

REGENT STUDIES
Focused education on life's walk!
www.regentstudies.com

# How Many Hours?

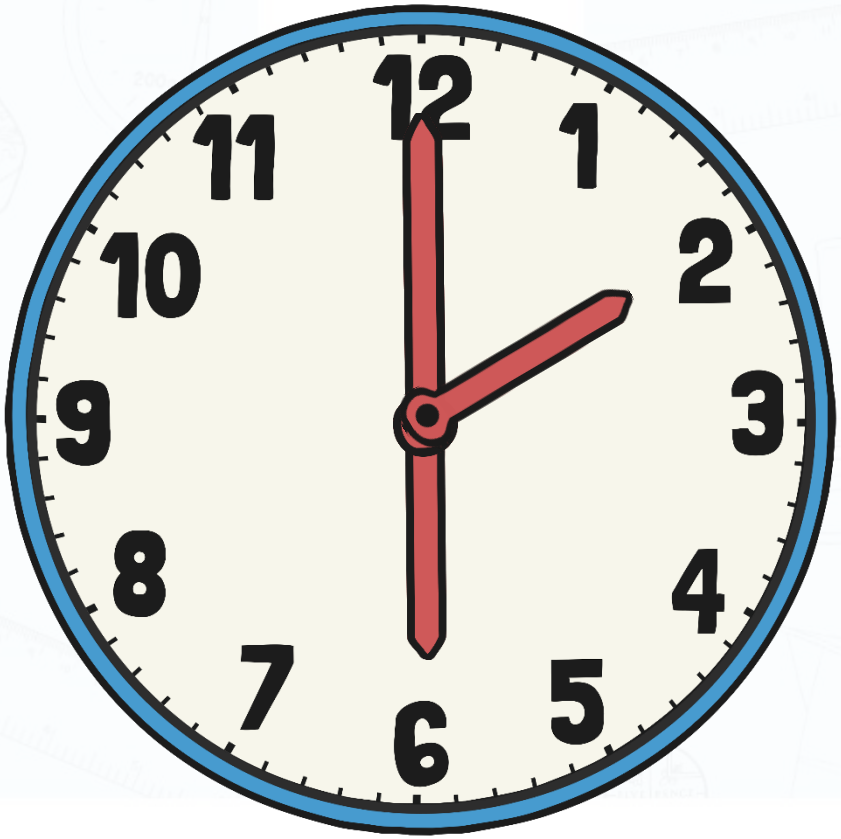

How many hours has it been since 2 o'clock?

It has been 4 hours since 2 o'clock.

REGENT STUDIES
Focused education on life's walk!
www.regentstudies.com

# How Many Hours?

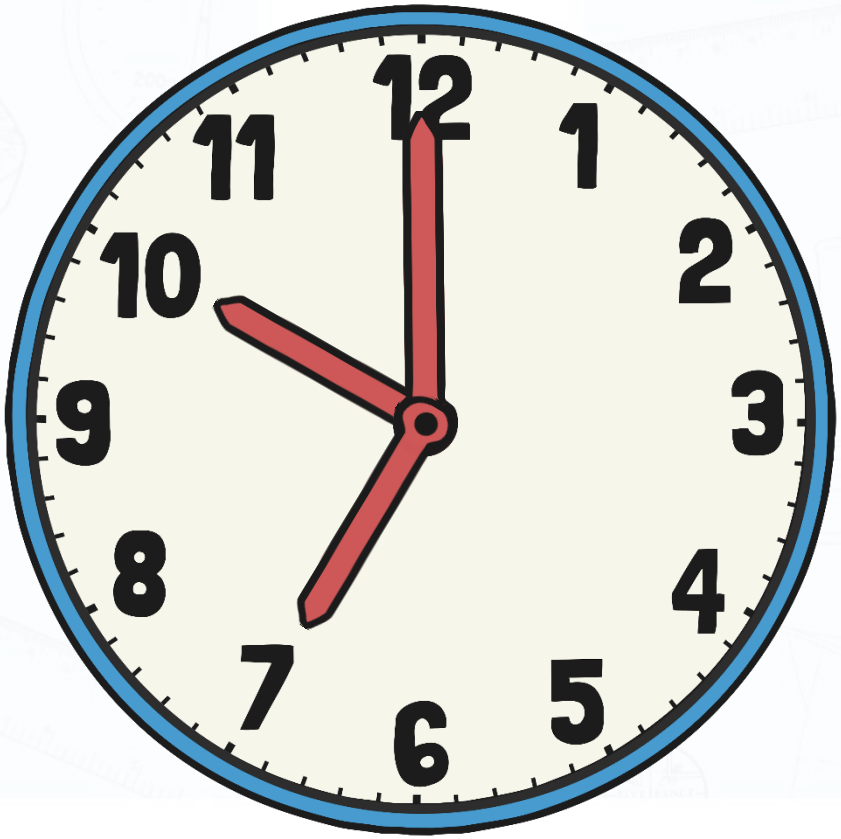

How many hours has it been since 7 o'clock?

It has been 3 hours since 7 o'clock.

REGENT STUDIES
Focused education on life's walk!
www.regentstudies.com

# How Many Hours?

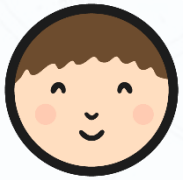

## Measuring Time in Hours

I can measure and record time in hours.

It is 12 o'clock. How much later will it be when the clocks show these times?

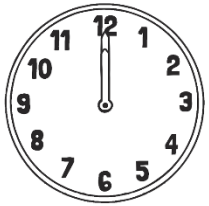

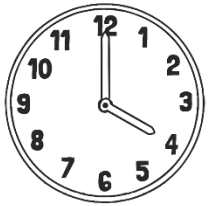

_____ hours later

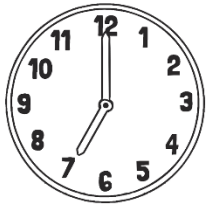

_____ hours later

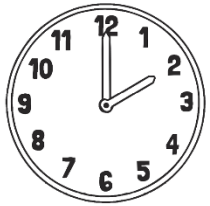

_____ hours later

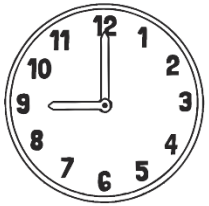

_____ hours later

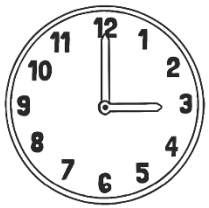

_____ hours later

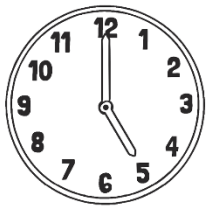

_____ hours later

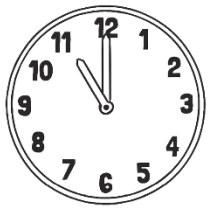

_____ hours later

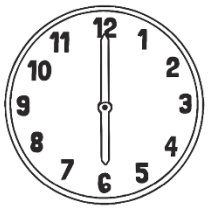

_____ hours later

REGENT STUDIES
Focused education on life's walk!
www.regentstudies.com

## Diving into Mastery

Dive in by completing your own activity!

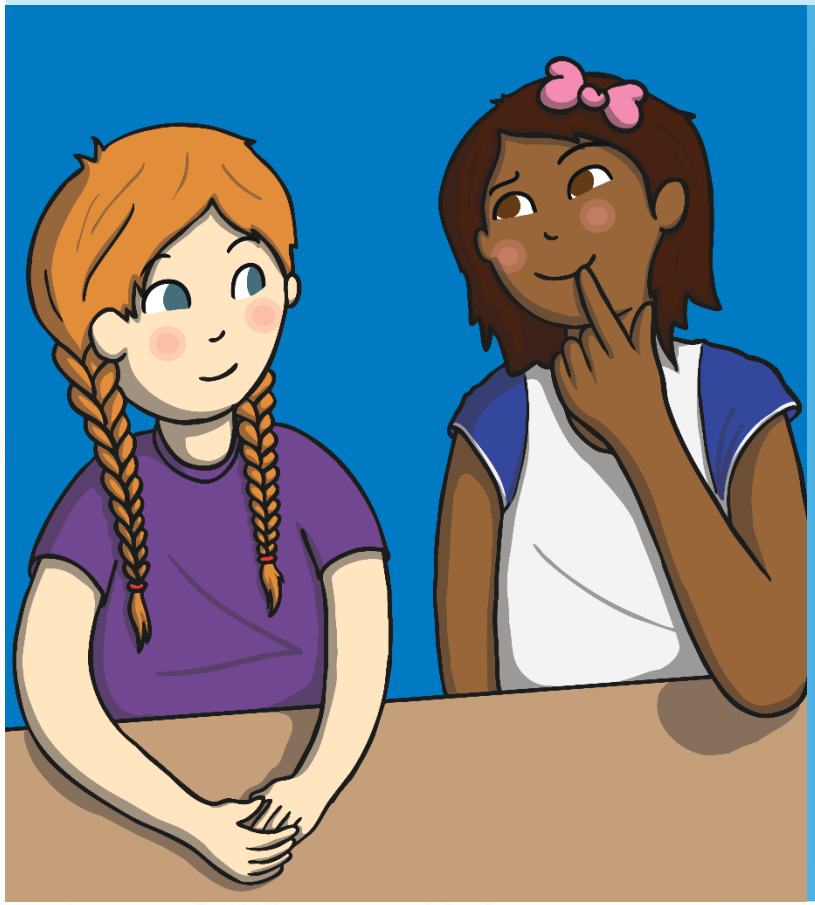

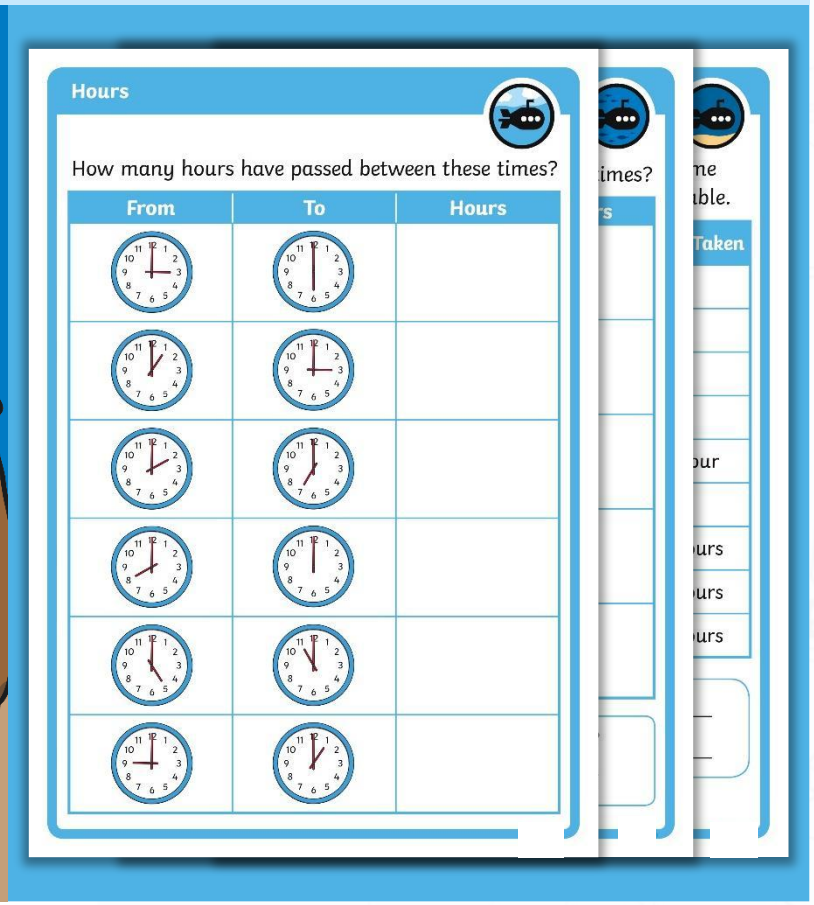

Hours

How many hours have passed between these times?

| From | To | Hours |
|---|---|---|
| | | |
| | | |
| | | |
| | | |
| | | |
| | | |

REGENT STUDIES
Focused education on life's walk!
www.regentstudies.com

# Hours Problems

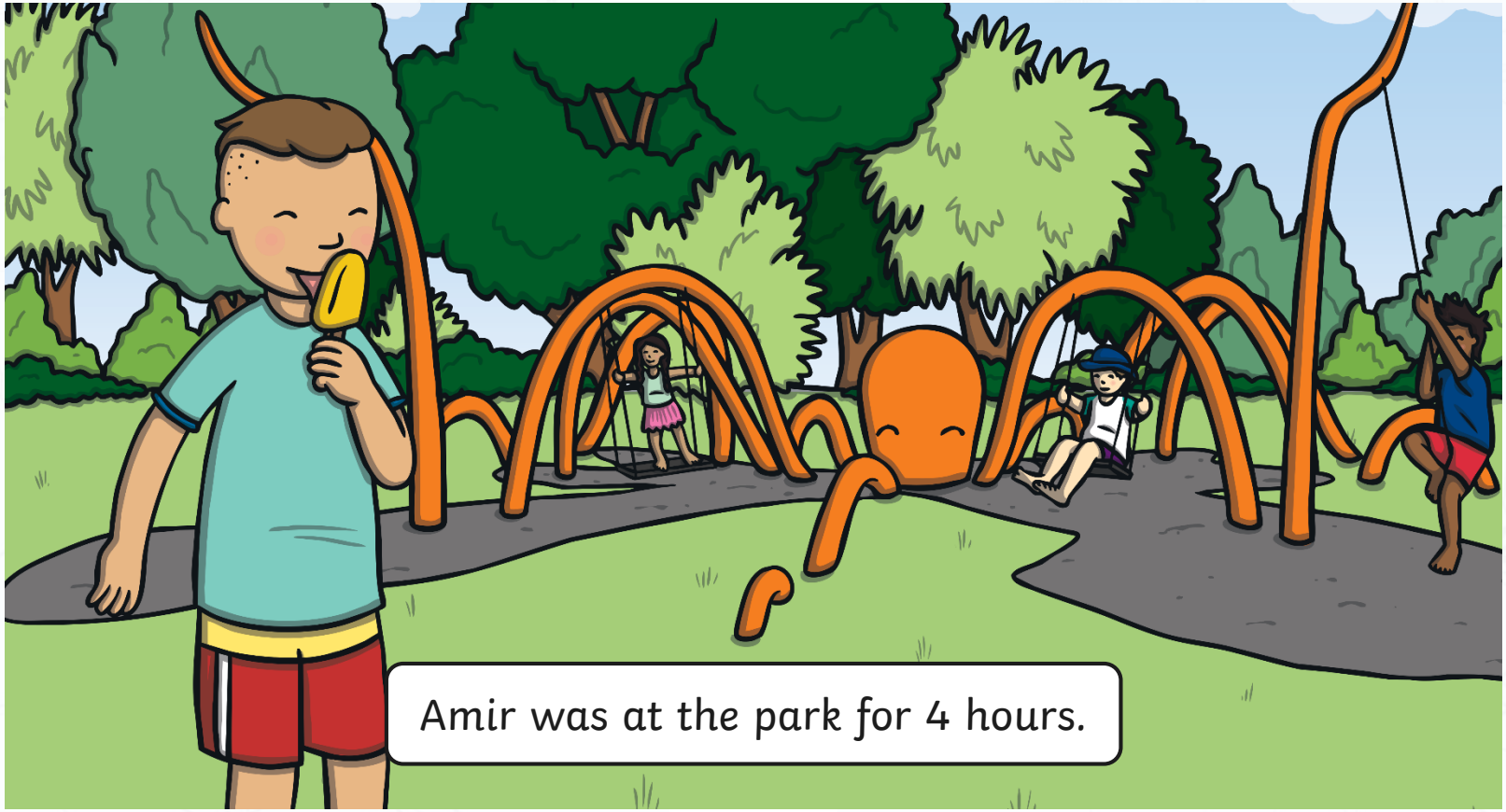

Amir went to the park at 3 o'clock. He came home at 7 o'clock. How many hours was Amir at the park?

REGENT STUDIES
Focused education on life's walk!
www.regentstudies.com

# Hours Problems

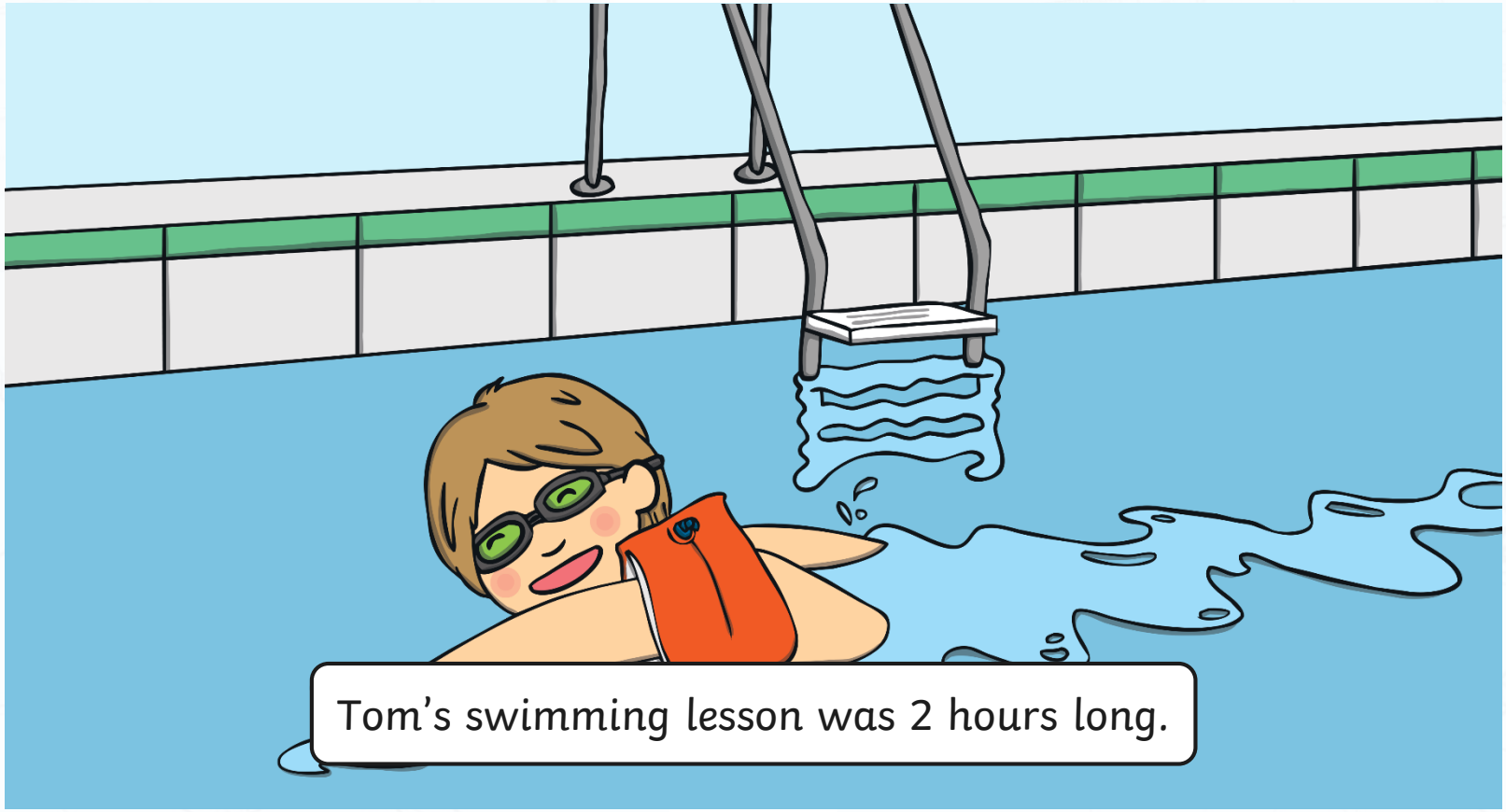

Tom started his swimming lesson at 10 o'clock. The lesson finished at 12 o'clock. How many hours long was Tom's swimming lesson?

REGENT STUDIES
Focused education on life's walk!
www.regentstudies.com

# Hours Problems

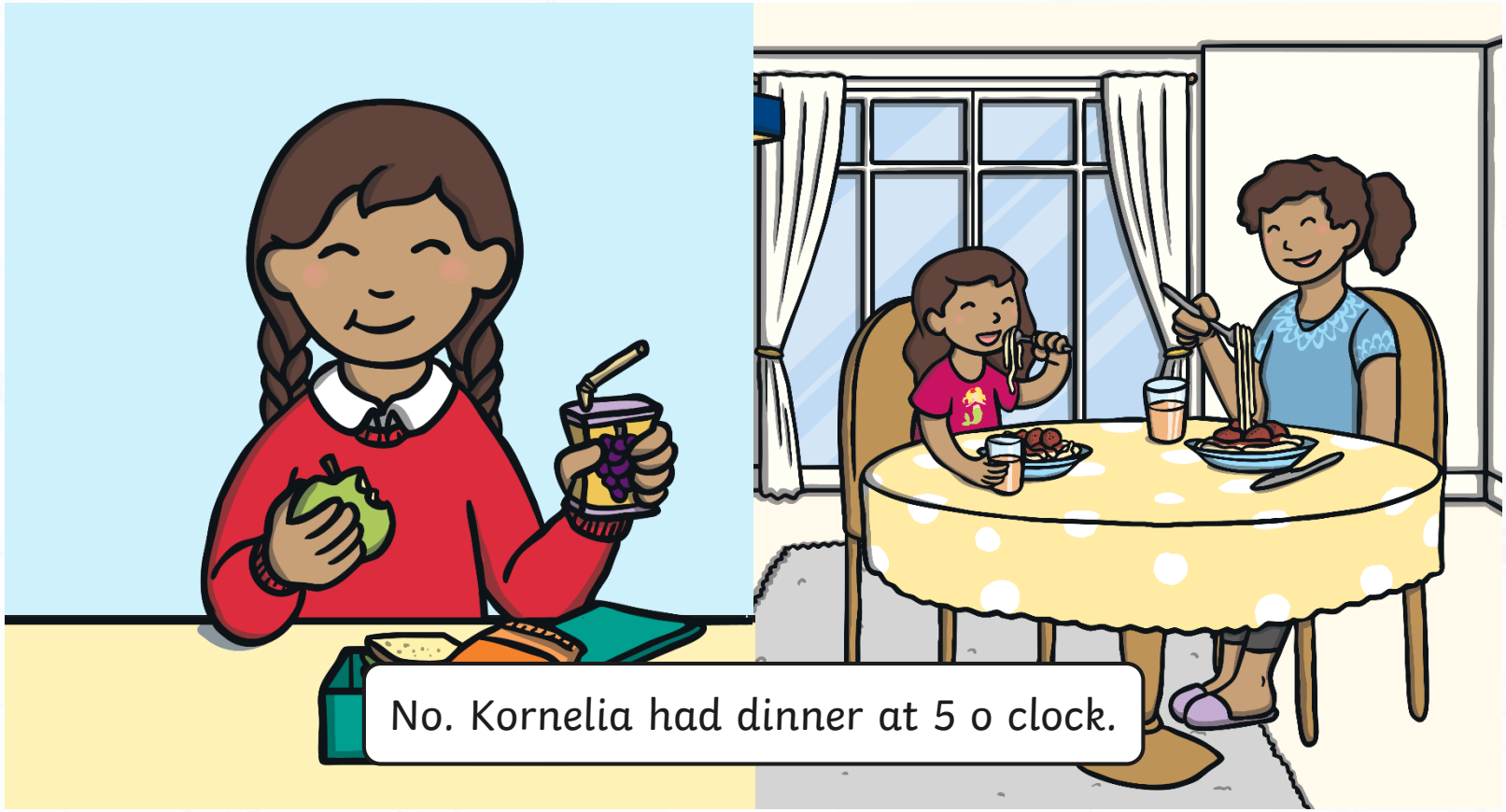

Kornelia had lunch at 1 o'clock. 4 hours later, she had dinner. She had dinner at 6 o'clock. Is this true?

REGENT STUDIES
Focused education on life's walk!
www.regentstudies.com

# Aim

- I can measure and record time in hours.

# Success Criteria

- I can count how many hours have passed between two times.
- I can record my answers.

REGENT STUDIES
Focused education on life's walk!
www.regentstudies.com

REGENT STUDIES
Focused education on life's walk!
www.regentstudies.com